Adding Integers

Name _____

Key Concept and Vocabulary

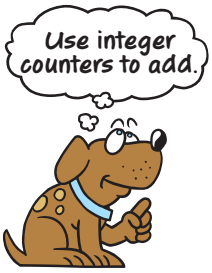

3 −5 −2

$3 + (-5) = 2$

plus equals

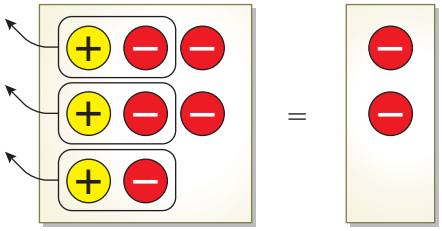

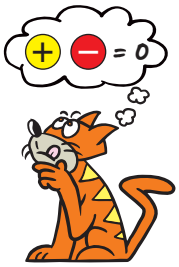

PRACTICE MAKES *PURR*-FECT™

Check your answers at BigIdeasMath.com.

Draw the integer counters. Write the integers in ☐.

1.

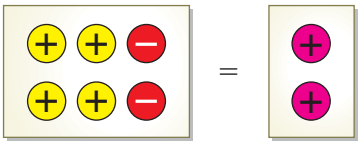

4 + (−2) = 2

2.

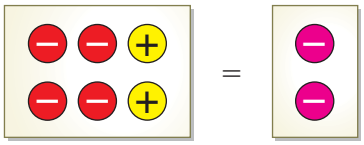

−4 + 2 = −2

3.

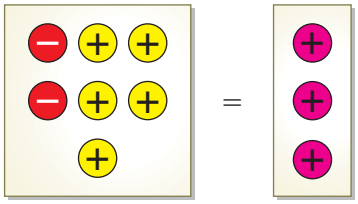

−2 + 5 = 3

4.

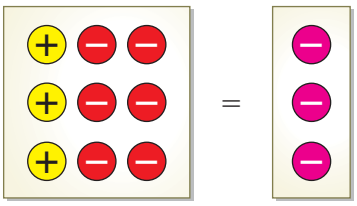

3 + (−6) = −3

5. TEMPERATURE The temperature went up 6 degrees. What is the new temperature?

2 degrees

6.

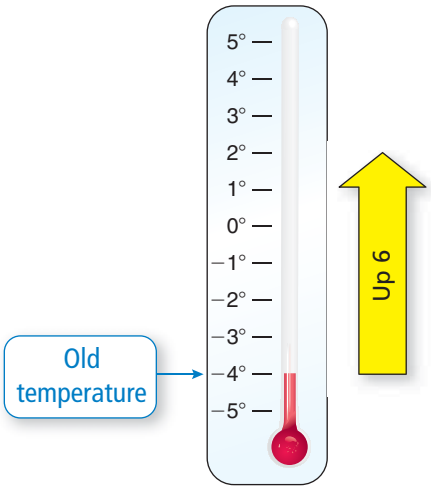

TEMPERATURE Write the addition problem shown by the thermometer.

−4 + 6 = 2

Copyright © Big Ideas Learning, LLC