Mixed Numbers

Name _____

Key Concept and Vocabulary

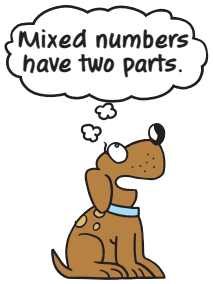

Improper fraction — Sum — Mixed number

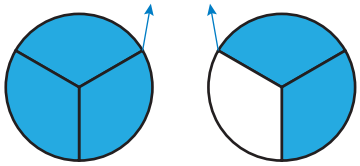

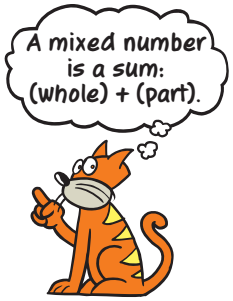

$$\frac{5}{3} = \frac{3}{3} + \frac{2}{3} = 1\frac{2}{3}$$

PRACTICE MAKES *PURR*-FECT™

Check your answers at BigIdeasMath.com.

Write the improper fraction as a mixed number.

Improper fraction — Sum — Mixed number

1.

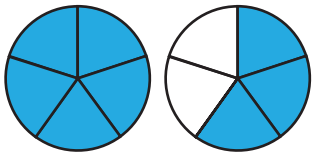

$$\frac{8}{5} = \frac{5}{5} + \frac{3}{5} = 1\frac{3}{5}$$

2.

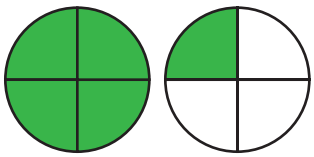

$$\frac{5}{4} = \frac{4}{4} + \frac{1}{4} = 1\frac{1}{4}$$

3.

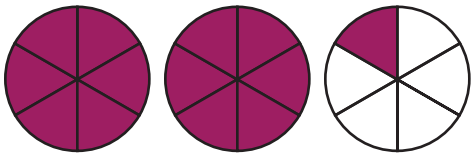

$$\frac{13}{6} = \frac{12}{6} + \frac{1}{6} = 2\frac{1}{6}$$

4.

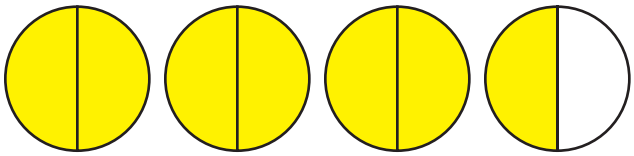

$$\frac{7}{2} = \frac{6}{2} + \frac{1}{2} = 3\frac{1}{2}$$

5.

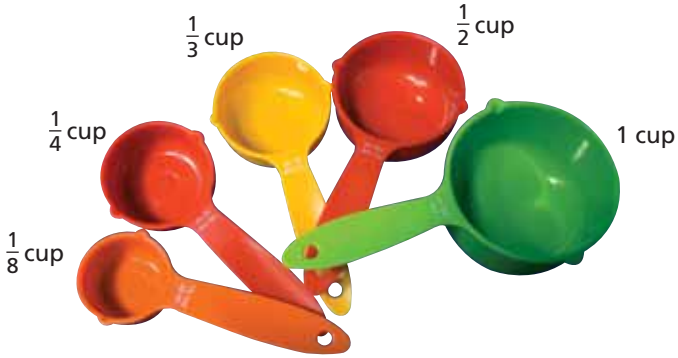

MEASURING CUPS A cinnamon roll recipe needs 7 cups of flour. You are making a half recipe. Circle *all* statements that are true.

- You need $\frac{7}{2}$ cups flour.
- You need $\frac{2}{7}$ cup flour.
- You need $3\frac{1}{2}$ cups flour.

Copyright © Big Ideas Learning, LLC