Dividing

Name _____

Key Concept and Vocabulary

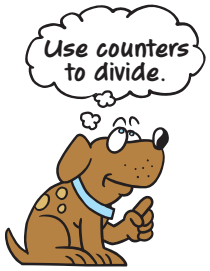

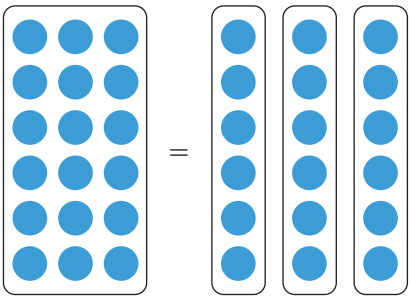

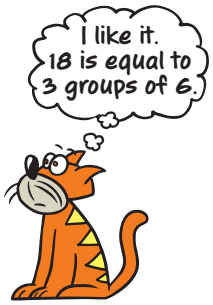

18 3 6

$18 \div 3 = 6$

divided by equals

PRACTICE MAKES *PURR*-FECT™

Check your answers at BigIdeasMath.com.

Draw the correct number of ●. Write the answer in ▭.

1.

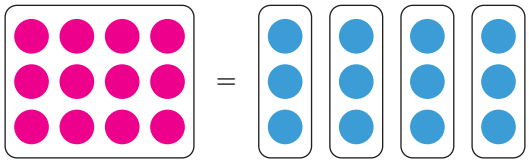

$12 \div 4 =$ 3

2.

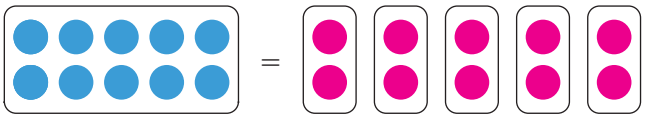

$10 \div 5 =$ 2

Write the problem in ▭.

3.

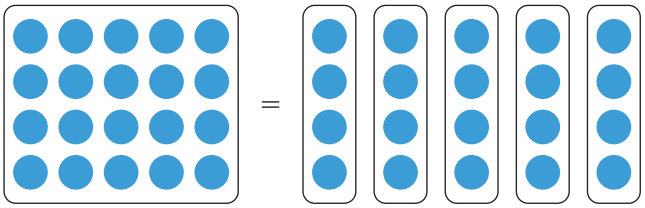

20 ÷ 5 = 4

4.

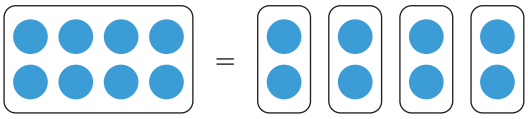

8 ÷ 4 = 2

5.

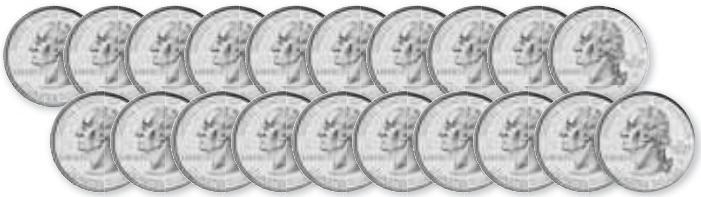

SHARING You have twenty quarters to share equally with four people. How many does each person get?

$20 \div 4 = 5$ quarters

Copyright © Big Ideas Learning, LLC