Factoring

Name _____

Key Concept and Vocabulary

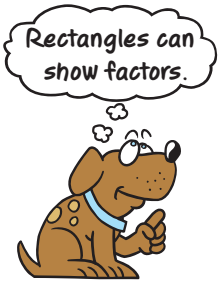

$12 = 1 \times 12$

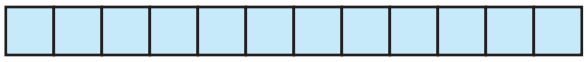

$12 = 2 \times 6$

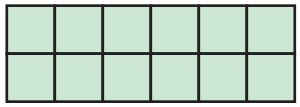

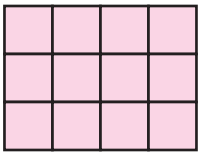

factors

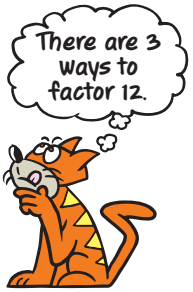

$12 = 3 \times 4$

PRACTICE MAKES *PURR*-FECT™

Check your answers at BigIdeasMath.com.

Write the factors shown by the rectangle.

1.

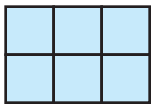

$6 = \boxed{2} \times \boxed{3}$

2.

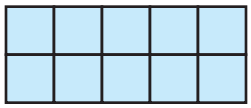

$10 = \boxed{2} \times \boxed{5}$

3.

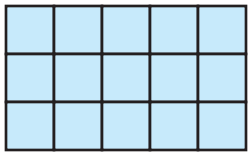

$15 = \boxed{3} \times \boxed{5}$

4. Factor 8 in 2 ways.

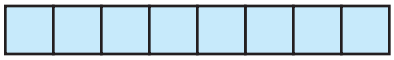

$8 = \boxed{1} \times \boxed{8}$

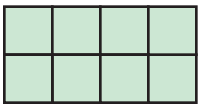

$8 = \boxed{2} \times \boxed{4}$

Draw and shade a rectangle that shows the factors.

5.

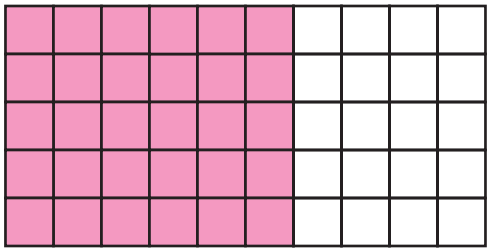

$30 = 5 \times 6$

6.

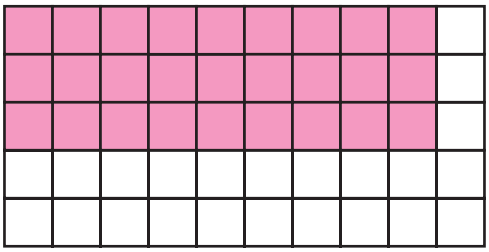

$27 = 3 \times 9$

7. **STARS AND STRIPES** Which American flag shows one way to factor 48? Circle the correct answer.

1959 Flag 1960 Flag

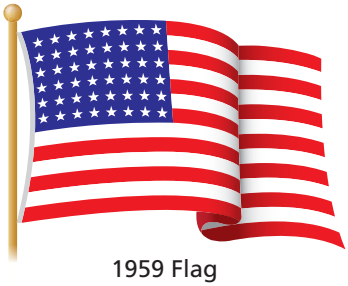

1959 Flag

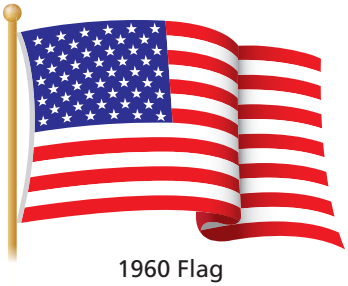

1960 Flag

Copyright © Big Ideas Learning, LLC