Equivalent Fractions

Name _____

Key Concept and Vocabulary

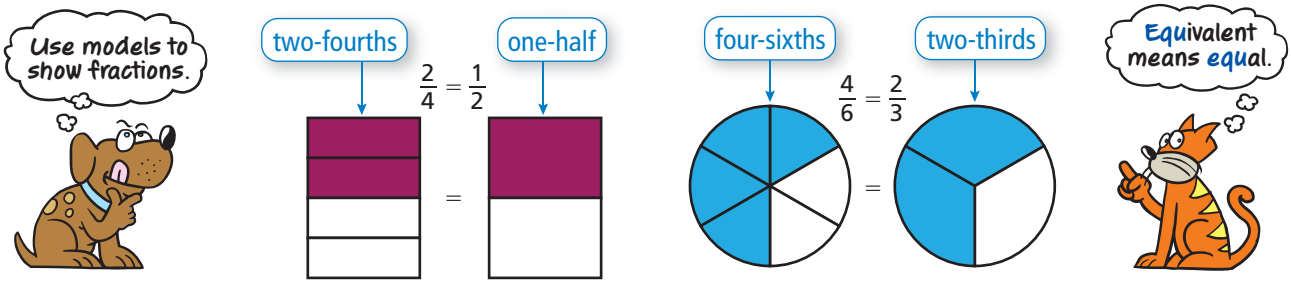

PRACTICE MAKES *PURR*-FECT™

Check your answers at BigIdeasMath.com.

Write the equivalent fractions in ☐.

1.

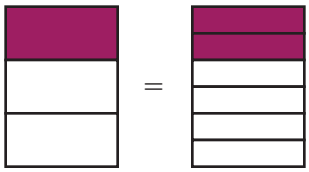

$\frac{\square}{\square} = \frac{\square}{\square}$

2.

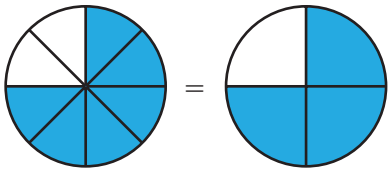

$\frac{\square}{\square} = \frac{\square}{\square}$

3.

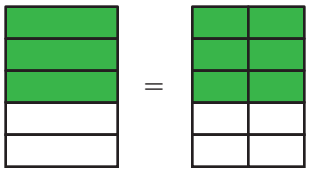

$\frac{\square}{\square} = \frac{\square}{\square}$

4.

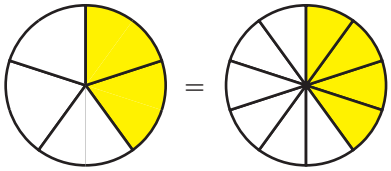

$\frac{\square}{\square} = \frac{\square}{\square}$

5.

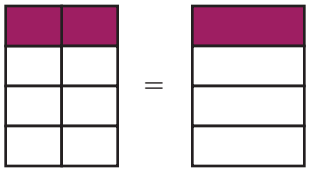

$\frac{\square}{\square} = \frac{\square}{\square}$

6.

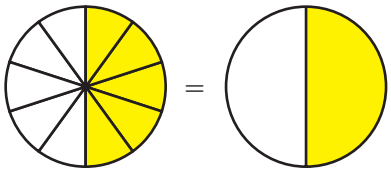

$\frac{\square}{\square} = \frac{\square}{\square}$

7.

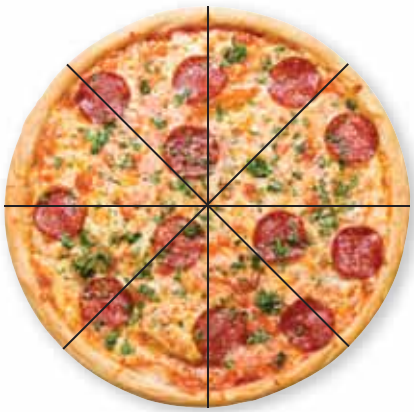

PIZZA You ate two pieces of the pizza. Circle *all* statements that true.

I ate one-fourth of the pizza.	I ate two-sixths of the pizza.
I ate three-eighths of the pizza.	I ate two-eighths of the pizza.

Copyright © Big Ideas Learning, LLC