Subtracting Like Fractions

Name _____

Key Concept and Vocabulary

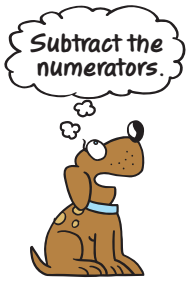

Subtract numerators.

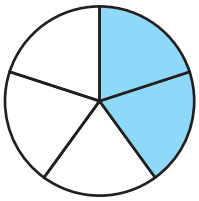

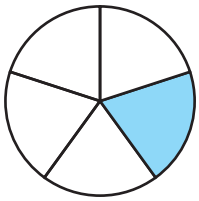

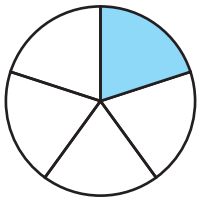

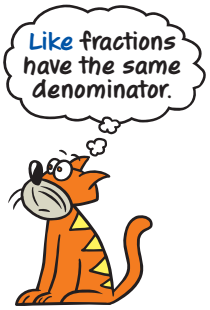

$$\frac{2}{5} - \frac{1}{5} = \frac{2-1}{5} = \frac{1}{5}$$

PRACTICE MAKES *PURR*-FECT™

Check your answers at BigIdeasMath.com.

Shade the difference. Then subtract the fractions. Show your work in ____.

1.

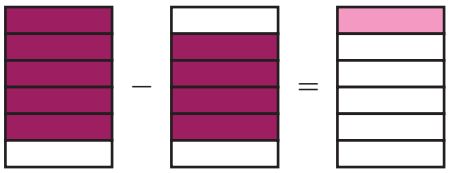

$$\frac{5}{6} - \frac{4}{6} = \frac{5-4}{6} = \frac{1}{6}$$

2.

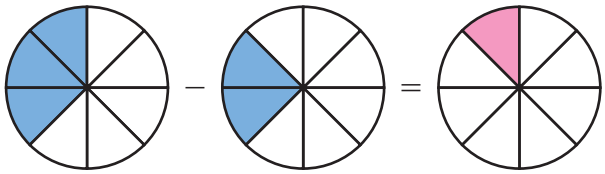

$$\frac{3}{8} - \frac{2}{8} = \frac{3-2}{8} = \frac{1}{8}$$

3.

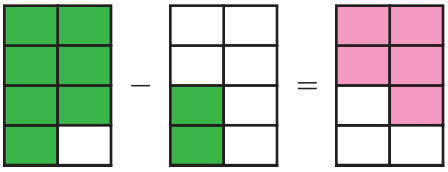

$$\frac{7}{8} - \frac{2}{8} = \frac{7-2}{8} = \frac{5}{8}$$

4.

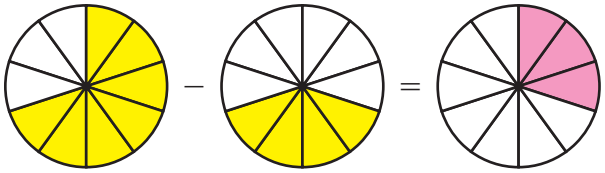

$$\frac{7}{10} - \frac{4}{10} = \frac{7-4}{10} = \frac{3}{10}$$

5.

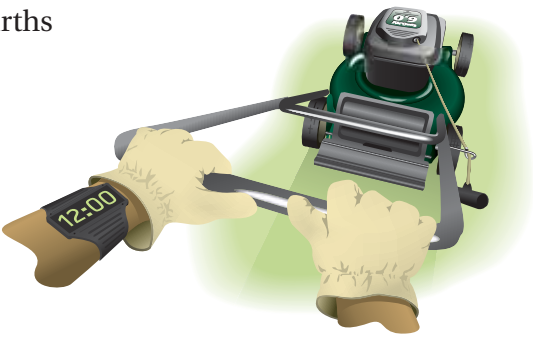

MOWING THE LAWN You have mowed about three-fourths of the lawn. How much do you have left?

$$\frac{4}{4} - \frac{3}{4} = \frac{1}{4}$$

$\frac{4}{4}$ is one whole.

Copyright © Big Ideas Learning, LLC