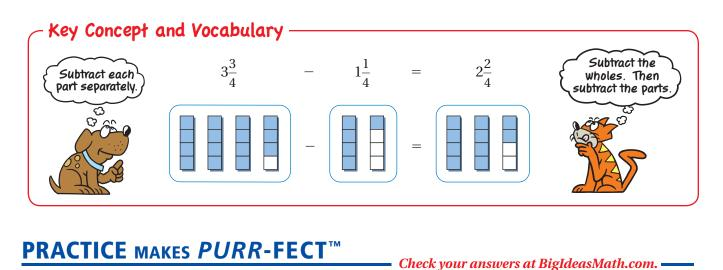
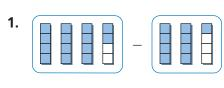
Subtracting Mixed Numbers

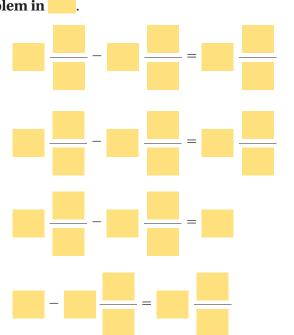
Name ____



Subtract the mixed numbers. Write the problem in



- 2.
- **3.**



5. PICTURE With the frame, the picture is 10 inches wide. How wide is the picture *without* the frame?



6. PICTURE Estimate the length of the picture with the frame.



