Rounding Decimals

Name _____

Key Concept and Vocabulary

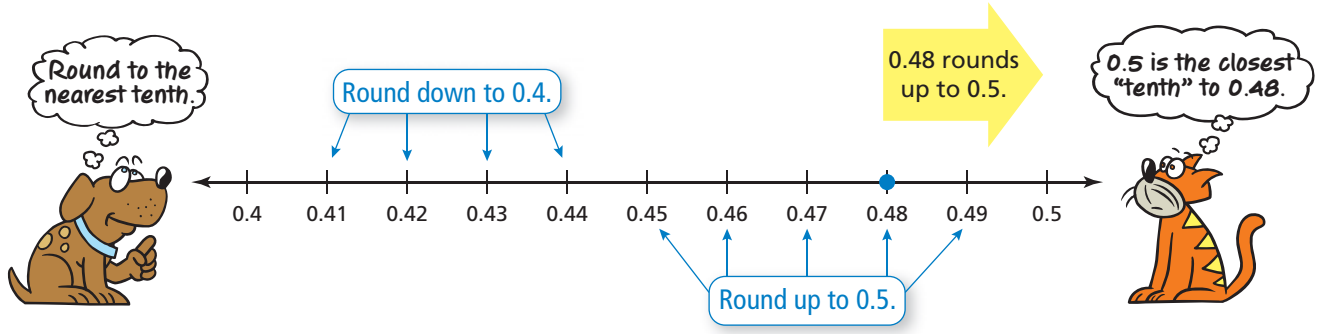

PRACTICE MAKES *PURR*-FECT™

Check your answers at BigIdeasMath.com.

Circle the closest "tenth." Then write the answer in ☐.

1. 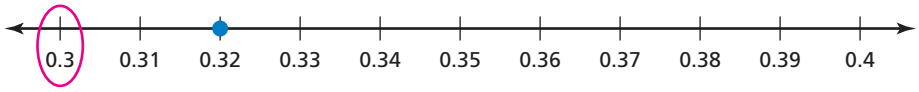

0.32 rounds to **0.3**.

2. 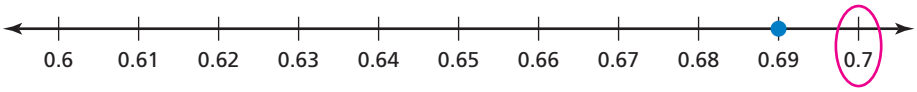

0.69 rounds to **0.7**.

3. 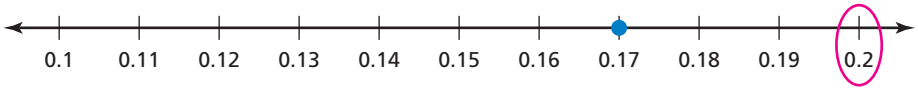

0.17 rounds to **0.2**.

4. 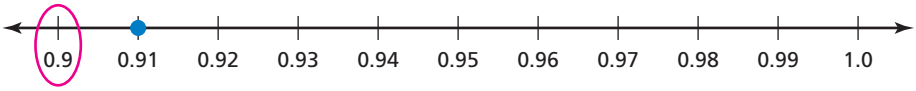

0.91 rounds to **0.9**.

Count the money. Circle the better statement.

5. 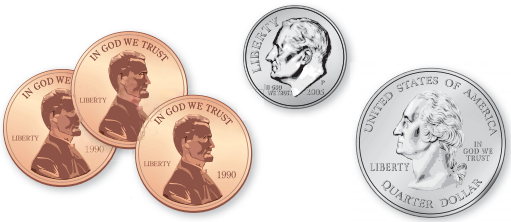

The total is about $0.40.

The total is about $0.30.

6. 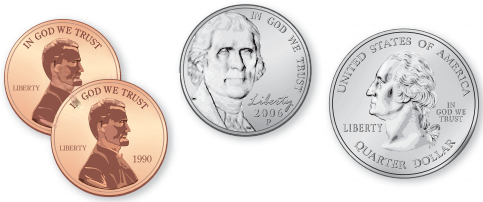

The total is about $0.40.

The total is about $0.30.

7.

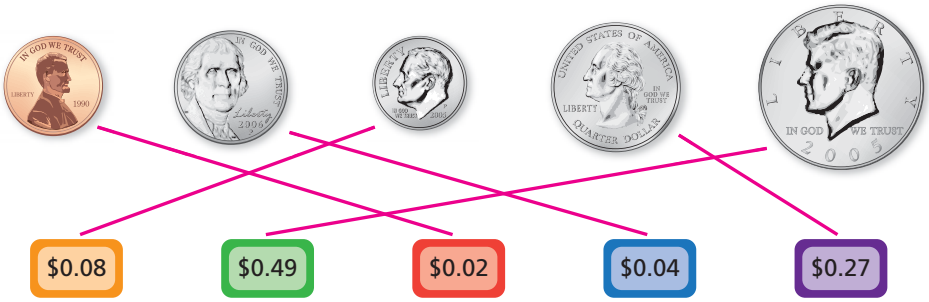

COINS Draw lines to match the coin to the closest price.

Copyright © Big Ideas Learning, LLC