Parallelograms and Trapezoids

Name _____

Key Concept and Vocabulary

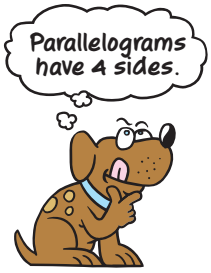

Parallelogram

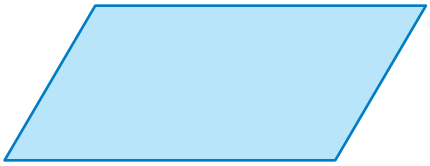

2 sets of parallel sides

Trapezoid

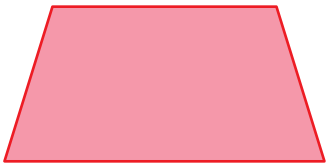

1 set of parallel sides

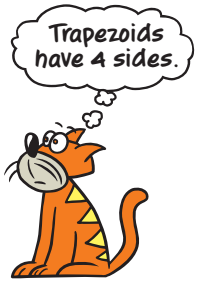

PRACTICE MAKES *PURR*-FECT™

Check your answers at BigIdeasMath.com.

Is the figure a *parallelogram*, a *trapezoid*, or *neither*? Circle the correct answer.

1.

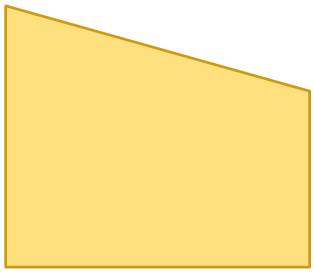

Parallelogram | Trapezoid | Neither

2.

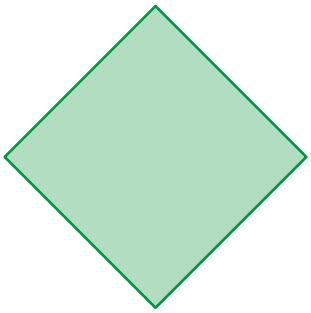

Parallelogram | Trapezoid | Neither

3.

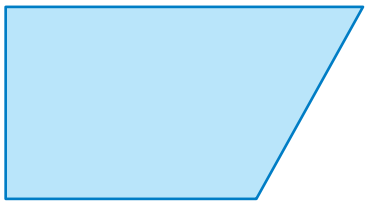

Parallelogram | Trapezoid | Neither

4.

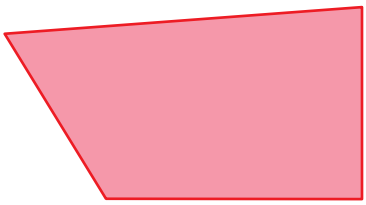

Parallelogram | Trapezoid | Neither

5. **PARALLELOGRAM LIFT** Why is this called a parallelogram lift?

6.

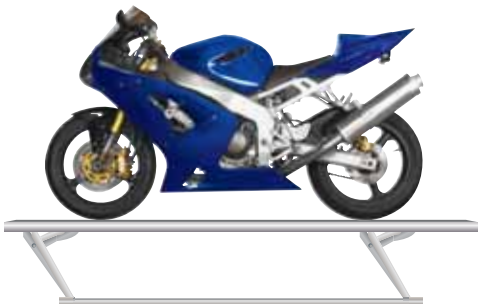

PARALLELOGRAM LIFT Trace the parallelogram in the lift.

Copyright © Big Ideas Learning, LLC