Area of a Circle

Name _____

Key Concept and Vocabulary

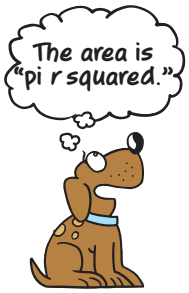

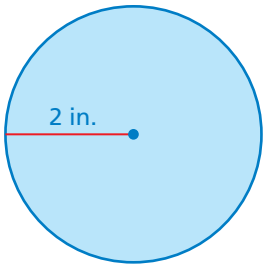

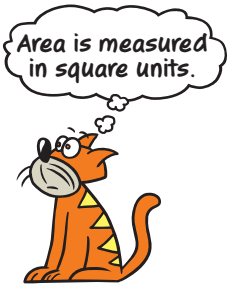

Pi

$\pi \approx 3.14$

$A = \pi r^2$

$\approx 3.14 \times 2^2$

$= 12.56 \text{ in.}^2$

PRACTICE MAKES *PURR*-FECT™

Check your answers at BigIdeasMath.com.

Find the area of the circle. Include the units in your answer.

1.

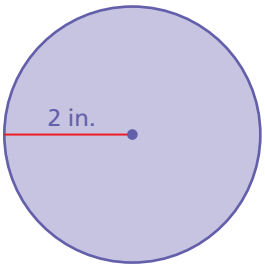

$A = \pi r^2$

$\approx 3.14 \times 2^2$

$= 12.56 \text{ in.}^2$

2.

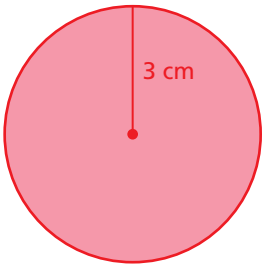

$A = \pi r^2$

$\approx 3.14 \times 3^2$

$= 28.26 \text{ cm}^2$

3.

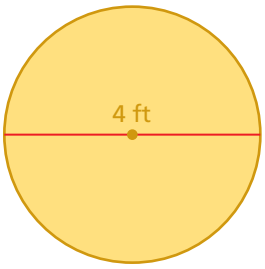

$A = \pi r^2$

$\approx 3.14 \times 2^2$

$= 12.56 \text{ ft}^2$

4.

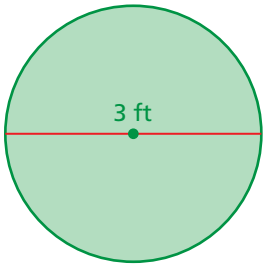

$A = \pi r^2$

$\approx 3.14 \times 1.5^2$

$= 7.065 \text{ ft}^2$

5.

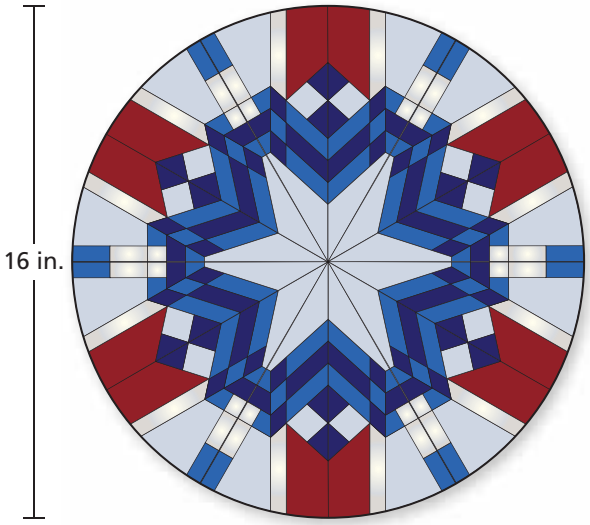

STAINED GLASS Find the area of the stained glass window.

Area $\approx$ 200.96 in.^2

6. **COST** The colored glass costs \$0.25 per square inch. How much does it cost to buy the glass to make the stained glass window?

Cost $\approx$ \$ 50.24

Copyright © Big Ideas Learning, LLC