Mode

Name _____

Key Concept and Vocabulary

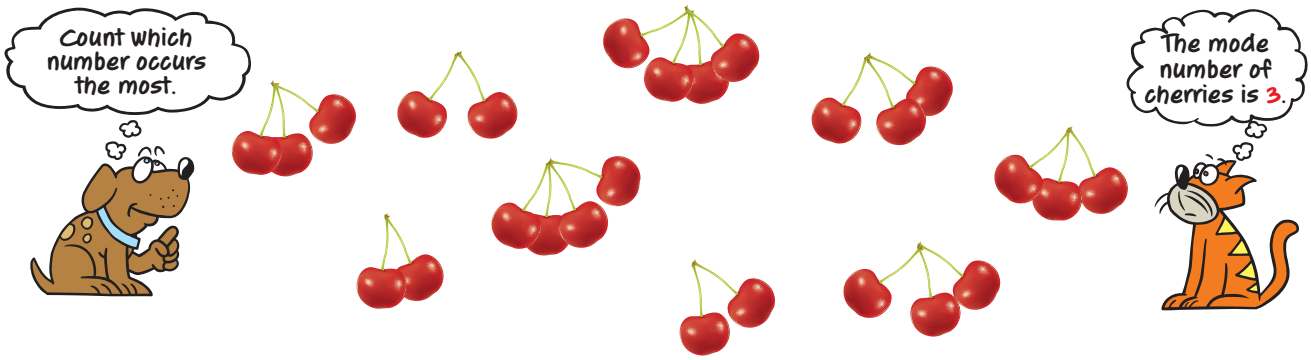

PRACTICE MAKES *PURR*-FECT™

Check your answers at BigIdeasMath.com.

1.

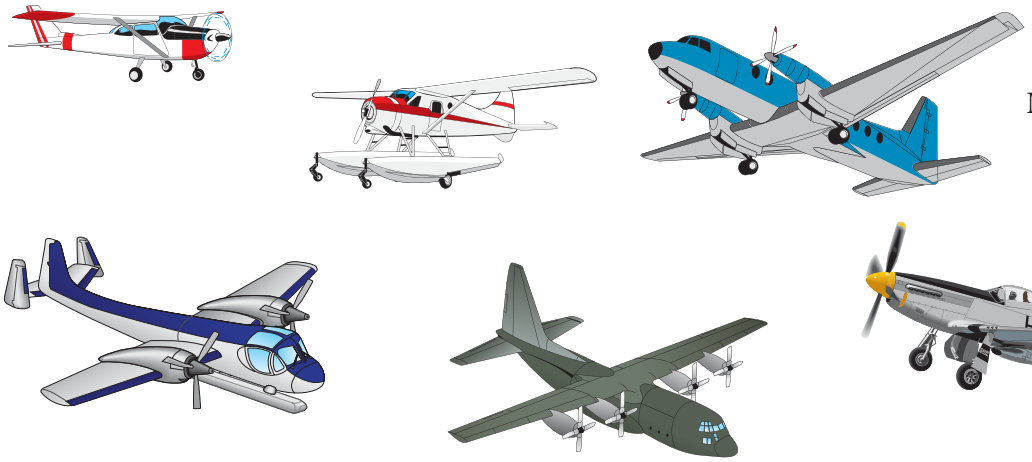

PROPELLERS Find the mode number of propeller engines.

Mode = 1

2. SALMON WEIGHTS Find the mode of the salmon weights. Include the units in your answer.

Mode = 24 lb

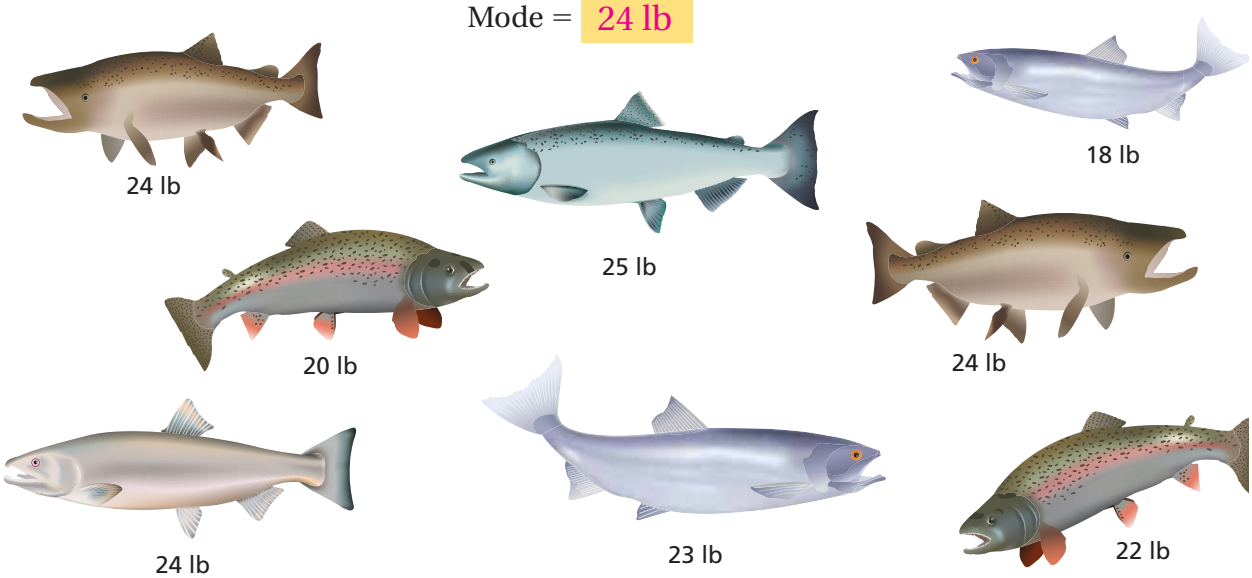

Copyright © Big Ideas Learning, LLC