Function Rules

Name _____

Key Concept and Vocabulary

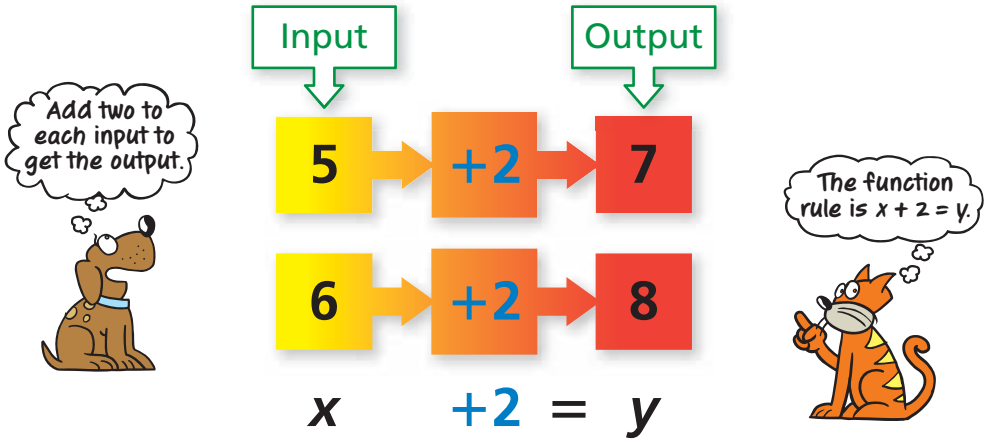

PRACTICE MAKES *PURR*-FECT™

Check your answers at BigIdeasMath.com.

Identify the function rule.

1.

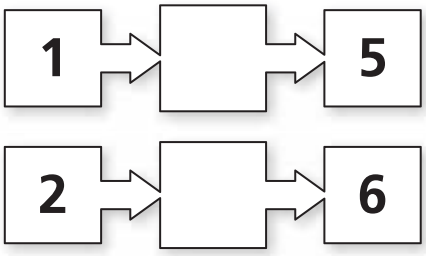

The function rule is _____.

2.

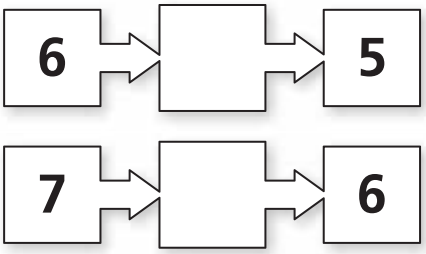

The function rule is _____.

3.

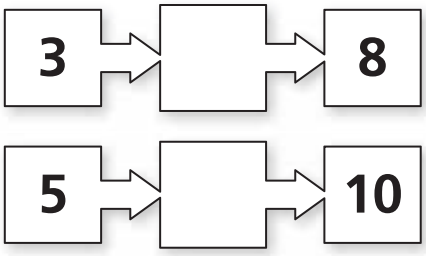

The function rule is _____.

4.

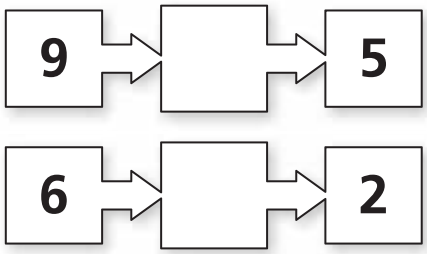

The function rule is _____.

Copyright © Big Ideas Learning, LLC