English Spanish

7.3 Scatter Plots and Lines of Best Fit

STATE STANDARDS
MA.8.S.3.1

Essential Question How can you use data to predict an event?

Share Your Work at... My.BigIdeasMath.com

1 ACTIVITY: Representing Data by a Linear Equation

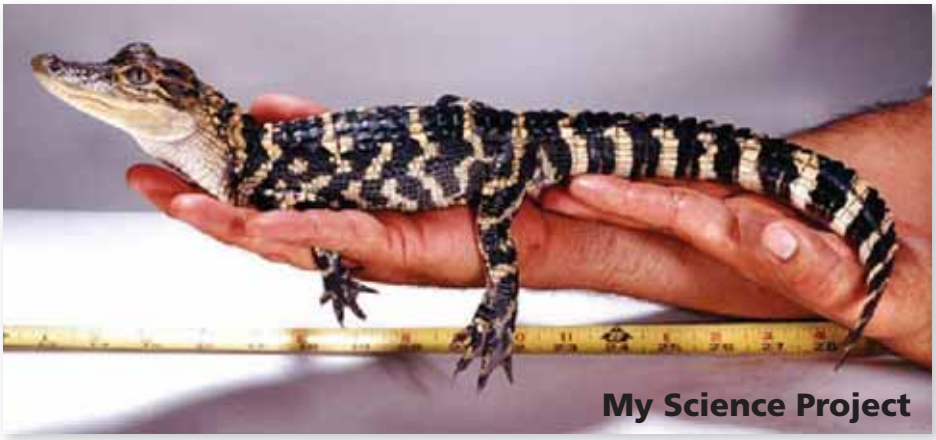

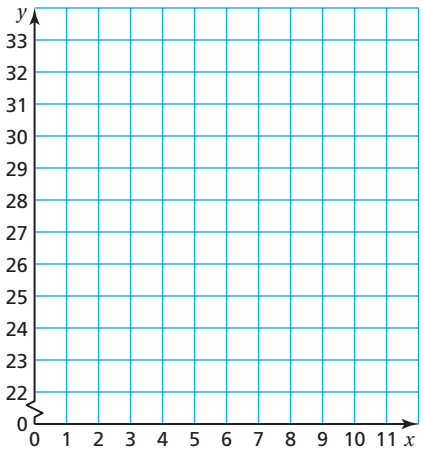

Work with a partner. You have been working on a science project for 8 months. Each month, you have measured the length of a baby alligator.

The table shows your measurements.

September April

Month, x	0	1	2	3	4	5	6	7
Length (in.), y	22.0	22.5	23.5	25.0	26.0	27.5	28.5	29.5

Use the following steps to predict the baby alligator's length next September.

a. Graph the data in the table.

b. Draw the straight line that you think best approximates the points.

c. Write an equation of the line you drew.

d. Use the equation to predict the baby alligator's length next September.

2 ACTIVITY: Representing Data by a Linear Equation

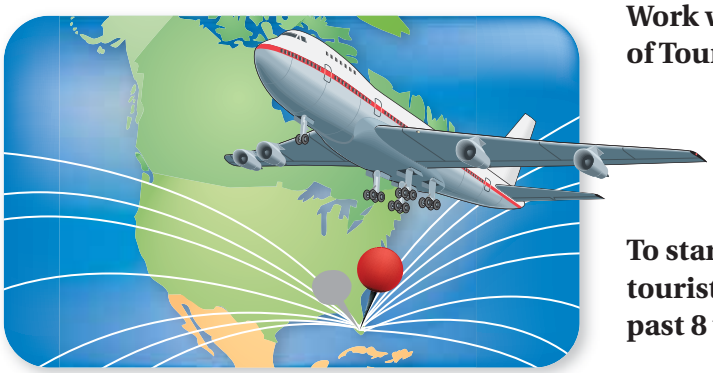

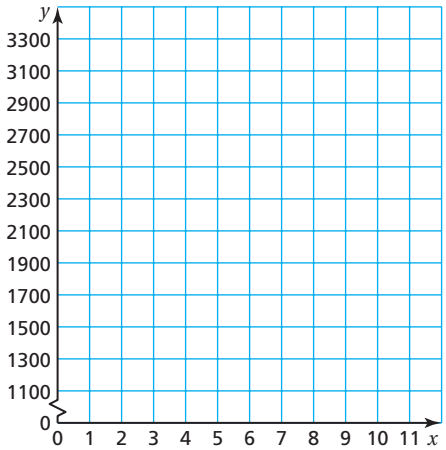

Work with a partner. You work for the Bureau of Tourism in Miami.

You are asked to predict the number of tourists from overseas who will visit Miami during the next 2 years.

To start, you find the number of overseas tourists who visited Miami during the past 8 years.

The table shows the results of your research.

7 years ago — this year

Year, x	0	1	2	3	4	5	6	7
Tourists (thousands), y	3270	3060	2990	2700	2540	2320	2150	1970

Use the following steps to predict the number of overseas tourists who will visit Miami during the next 2 years.

a. Graph the data in the table.

b. Draw the straight line that you think best approximates the points.

c. Write an equation of the line you drew.

d. Use the equation to predict the number of tourists during the next 2 years.

What Is Your Answer?

3. **IN YOUR OWN WORDS** How can you use data to predict an event?

4. Use the Internet or some other reference to find data that appear to have a linear pattern. List the data in a table and graph the data. Use an equation that is based on the data to predict a future event.

Practice Use what you learned about scatter plots and lines of best fit to complete Exercise 3 on page 293.

7.3 Lesson

Check It Out
Lesson Tutorials
BigIdeasMath.com

Key Vocabulary
scatter plot, *p. 290*
line of best fit, *p. 292*

Key Idea

Scatter Plot

A **scatter plot** is a graph that shows the relationship between two data sets. The two sets of data are graphed as ordered pairs in a coordinate plane.

EXAMPLE 1 Interpreting a Scatter Plot

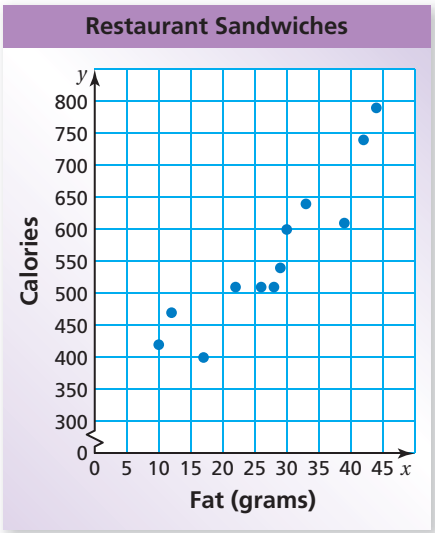

The scatter plot at the left shows the total fat (in grams) and the total calories in 12 restaurant sandwiches.

a. How many calories are in the sandwich that contains 17 grams of fat?

Draw a horizontal line from the point that has an x-value of 17. It crosses the y-axis at 400.

So, the sandwich has 400 calories.

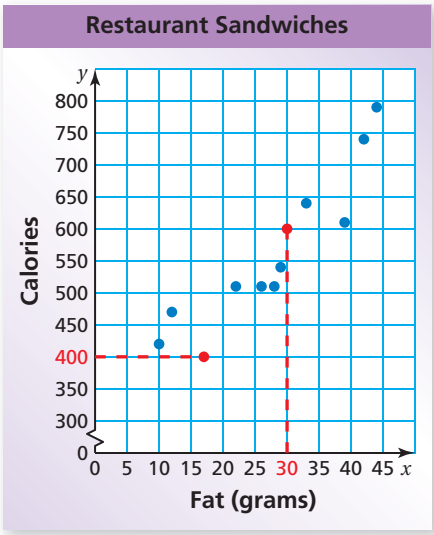

b. How many grams of fat are in the sandwich that contains 600 calories?

Draw a vertical line from the point that has a y-value of 600. It crosses the x-axis at 30.

So, the sandwich has 30 grams of fat.

c. What tends to happen to the number of calories as the number of grams of fat increases?

Looking at the graph, the plotted points go up from left to right.

So, as the number of grams of fat increases, the number of calories increases.

On Your Own

Now You're Ready
Exercises 4 and 5

1. **WHAT IF?** A sandwich has 650 calories. Based on the scatter plot in Example 1, how many grams of fat would you expect the sandwich to have? Explain your reasoning.

Multi-Language Glossary at BigIdeasMath.com.

A scatter plot can show that a relationship exists between two data sets.

Positive Relationship

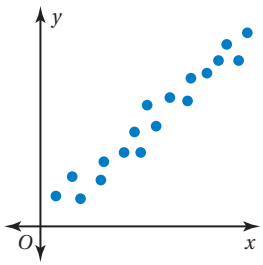

As x increases, y increases.

Negative Relationship

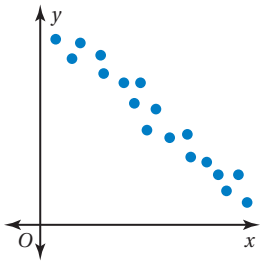

As x increases, y decreases.

No Relationship

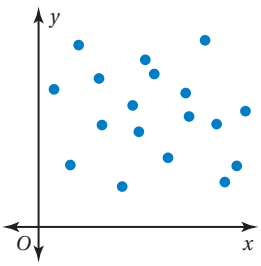

The points show no pattern.

EXAMPLE 2 Identifying a Relationship

Tell whether the data show a *positive*, a *negative*, or *no* relationship.

a.

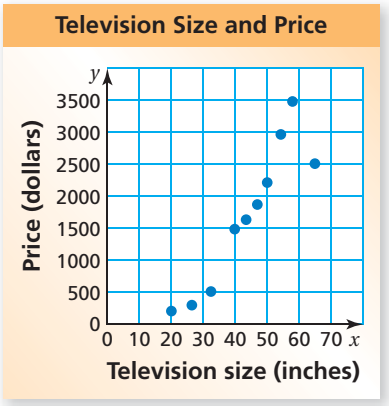

Television size and price

As the size of the television increases, the price increases.

So, the scatter plot shows a positive relationship.

b.

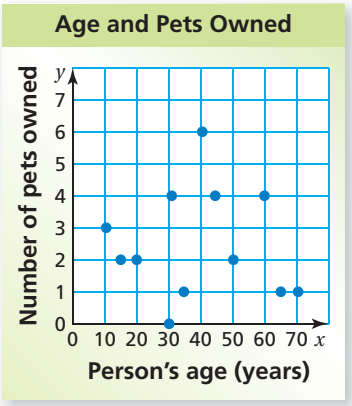

Age and number of pets owned

The number of pets owned does not depend on a person's age.

So, the scatter plot shows no relationship.

On Your Own

Now You're Ready
Exercises 6–8

Make a scatter plot of the data. Tell whether the data show a *positive*, a *negative*, or *no* relationship.

2.

Study Time (min), x	30	20	60	90	45	10	30	75	120	80
Test Score, y	87	74	92	97	85	62	83	90	95	91

3.

Age of a Car (years), x	1	2	3	4	5	6	7	8
Value (thousands), y	\$24	\$21	\$19	\$18	\$15	\$12	\$8	\$7

A **line of best fit** is a line drawn on a scatter plot that is close to most of the data points. It can be used to estimate data on a graph.

EXAMPLE 3 Finding a Line of Best Fit

Week, x	Sales (millions), y
1	\$19
2	\$15
3	\$13
4	\$11
5	\$10
6	\$8
7	\$7
8	\$5

The table shows the weekly sales of a DVD and the number of weeks since its release. (a) Make a scatter plot of the data. (b) Draw a line of best fit. (c) Write an equation of the line of best fit. (d) Predict the sales in week 9.

a.

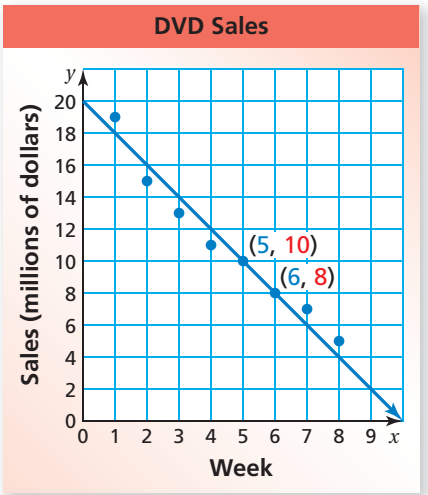

Plot the points in a coordinate plane. The scatter plot shows a negative relationship.

b. Draw a line that is close to the data points. Try to have as many points above the line as below it.

c. The line passes through (5, 10) and (6, 8).

$$\text{slope} = \frac{\text{rise}}{\text{run}} = \frac{-2}{1} = -2$$

Because the line crosses the y-axis at (0, 20), the y-intercept is 20.

So, the equation of the line of best fit is $y = -2x + 20$.

d. To predict the sales for week 9, substitute 9 for x in the equation of the line of best fit.

$y = -2x + 20$ Line of best fit

$= -2(9) + 20$ Substitute 9 for x.

$= 2$ Evaluate.

The sales in week 9 should be about \$2 million.

Study Tip

A line of best fit does not need to pass through any of the data points.

On Your Own

Now You're Ready
Exercise 11

4. The table shows the number of people who have attended a neighborhood festival over an 8-year period.

Year, x	1	2	3	4	5	6	7	8
Attendance, y	420	500	650	900	1100	1500	1750	2400

a. Make a scatter plot of the data.

b. Draw a line of best fit.

c. Write an equation of the line of best fit.

d. Predict the number of people who will attend the festival in year 10.

English Spanish

7.3 Exercises

Check It Out
Help with Homework
BigIdeasMath.com

Vocabulary and Concept Check

1. **VOCABULARY** What type of data are needed to make a scatter plot? Explain.
2. **WRITING** Explain why a line of best fit is helpful when analyzing data.

Practice and Problem Solving

3. **BLUEBERRIES** The table shows the weights y of x pints of blueberries.

Number of Pints, x	0	1	2	3	4	5
Weight (pounds), y	0	0.8	1.50	2.20	3.0	3.75

   a. Graph the data in the table.
   b. Draw the straight line that you think best approximates the points.
   c. Write an equation of the line you drew.
   d. Use the equation to predict the weight of 10 pints of blueberries.
   e. Blueberries cost $2.25 per pound. How much do 10 pints of blueberries cost?

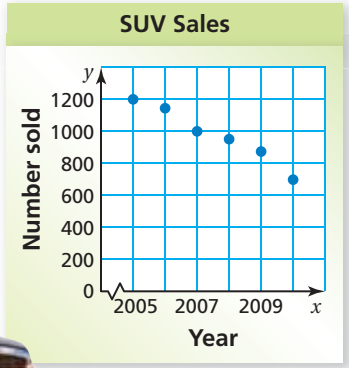

1 4. **SUVS** The scatter plot shows the number of sport utility vehicles sold in a city from 2005 to 2010.

   a. In what year were 1000 SUVs sold?
   b. About how many SUVs were sold in 2009?
   c. Describe the relationship shown by the data.

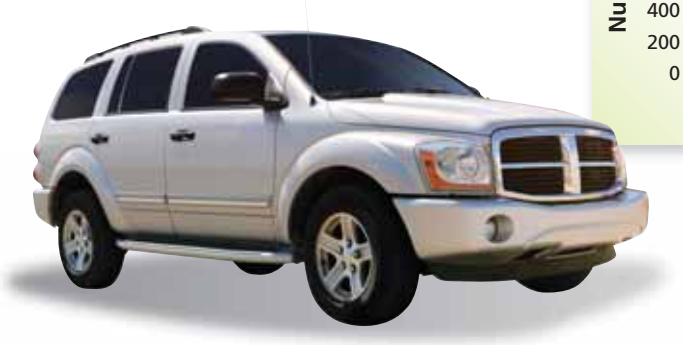

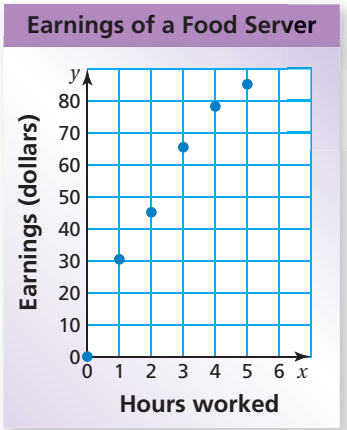

5. **EARNINGS** The scatter plot shows the total earnings (wages and tips) of a food server during 1 day.

   a. About how many hours must the server work to earn $70?
   b. About how much did the server earn for 5 hours of work?
   c. Describe the relationship shown by the data.

Tell whether the data show a *positive*, a *negative*, or *no* relationship.

2 **6.**

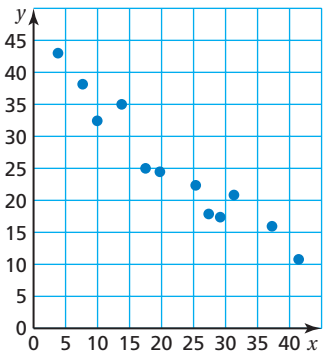

7.

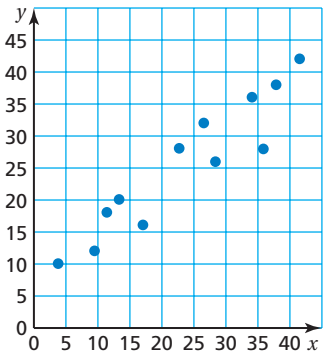

8.

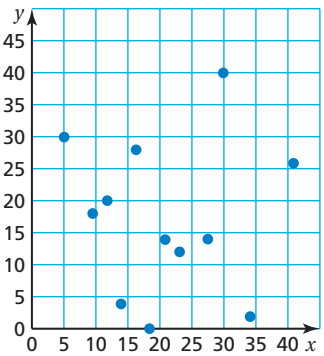

9.

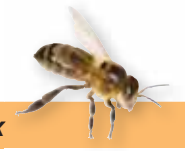

HONEYBEES The table shows the number of honeybee colonies in the United States from 2003 to 2006. What type of relationship do the data show?

Year, x	2003	2004	2005	2006
Honeybee Colonies (millions), y	2.599	2.556	2.413	2.392

10. **OPEN-ENDED** Describe a set of real-life data that has a positive relationship.

3 **11.** **VACATION** The table shows the distance you travel over a 6-hour period.

Hours, x	Distance (miles), y
1	62
2	123
3	188
4	228
5	280
6	344

a. Make a scatter plot of the data.

b. Draw a line of best fit.

c. Write an equation of the line of best fit.

d. Predict the distance you will travel in 7 hours.

12.

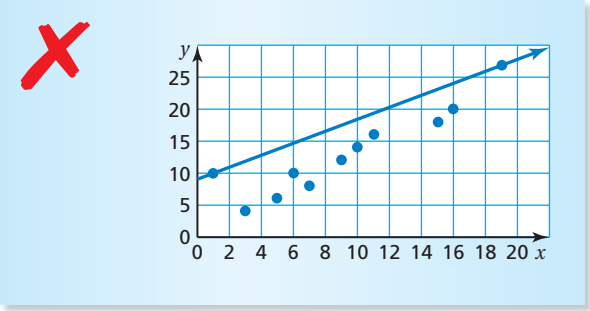

ERROR ANALYSIS Describe and correct the error in drawing the line of best fit.

13.

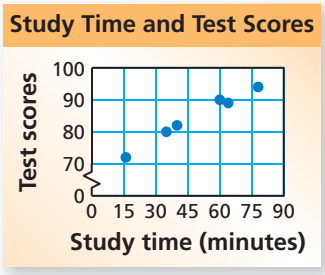

TEST SCORES The scatter plot shows the relationship between the number of minutes spent studying and the test scores for a science class.

a. What type of relationship does the data show?

b. Interpret the relationship.

14. **REASONING** A data set has no relationship. Is it possible to find the line of best fit for the data? Explain.

15.

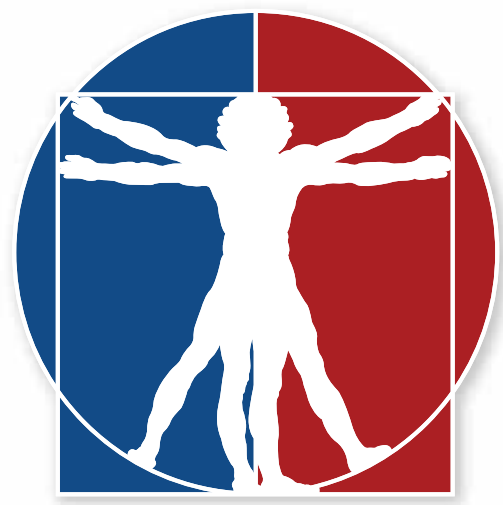

PROJECT Use a ruler or a yardstick to find the height and arm span of three people.

a. Make a scatter plot using the data you collected. Then draw the line of best fit for the data.

b. Use your height and the line of best fit to predict your arm span.

c. Measure your arm span. Compare the result with your prediction in part (b).

d. Is there a relationship between a person's height x and arm span y? Explain.

16. Critical Thinking The table shows the price of admission to a local theater and the yearly attendance for several years.

Price of Admission (dollars), x	Yearly Attendance, y
19.50	50,000
21.95	48,000
23.95	47,500
24.00	40,000
24.50	45,000
25.00	43,500

a. Identify the outlier.

b. How does the outlier affect the line of best fit? Explain.

c. Make a scatter plot of the data and draw the line of best fit.

d. Use the line of best fit to predict the attendance when the admission cost is \$27.

Fair Game Review What you learned in previous grades & lessons

Use a graph to solve the equation. Check your solution. SECTION 2.7

17. $5x = 2x + 6$

18. $7x + 3 = 9x - 13$

19. $\frac{2}{3}x = -\frac{1}{3}x - 4$

20.

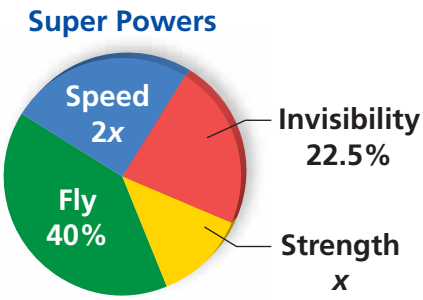

MULTIPLE CHOICE The circle graph shows the super powers chosen by a class. What percent of the students want strength as their super power?

SKILLS REVIEW HANDBOOK

Ⓐ 10.5% Ⓑ 12.5%

Ⓒ 15% Ⓓ 25%